12.1-12.2 Congruence Properties and Constructions

Congruent-- two shapes are congruent if every corresponding measurable quantity for each of them is the same. (Notation: ≅)

Similar--two shapes are similar if they are the exact same shape, but they are scaled versions of each other. (Notation: ~)

Example: (Triangles)

①

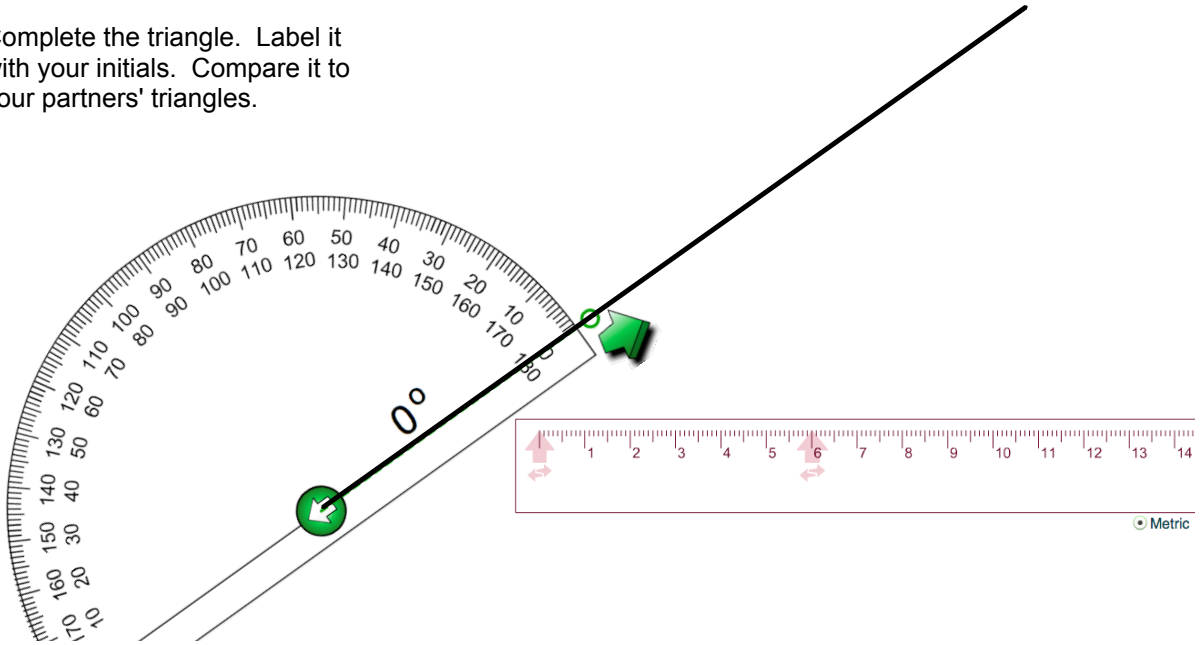

Draw a segment of length 6 cm on your paper.
Do not make it horizontal or vertical.

At one end, draw a 40º angle.

At the other end draw a 70º angle.

Complete the triangle. Label it with your initials. Compare it to your partners' triangles.

②

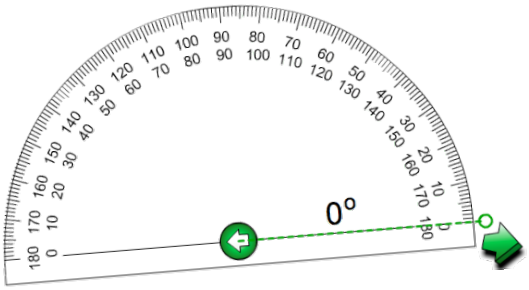

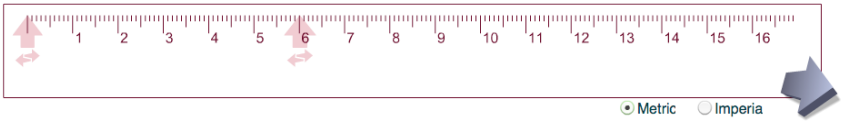

Draw a 120º angle on your paper.

Make one side of the angle 6 cm and the other 8 cm. Complete the triangle.

③

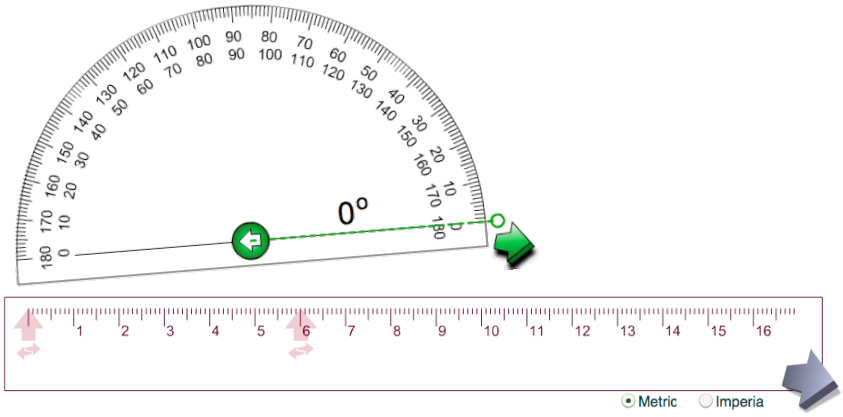

Draw a triangle with these parts - in order

Side 8 cm. Angle 50º Next angle (not on the 8cm. segment) 70º

④

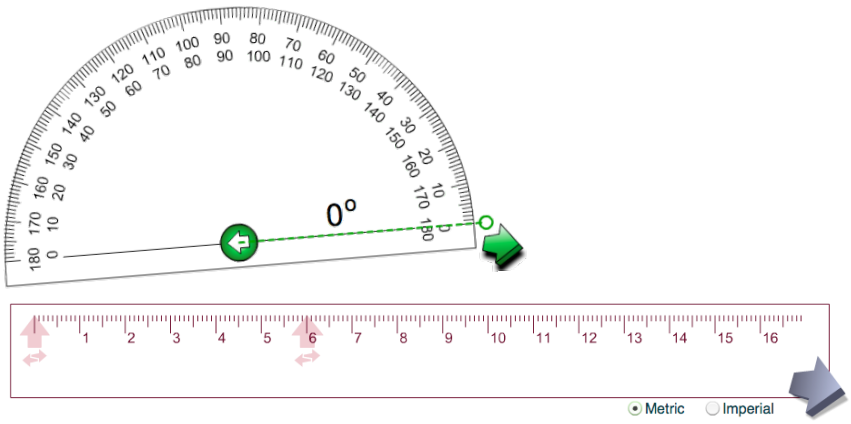

Draw this one:

Angle = 40º Side = 8 cm Side = 6cm
The angle is NOT between the two sides.

⑤

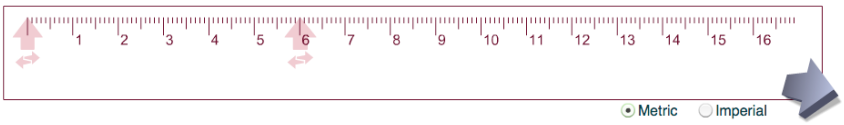

Draw a triangle with these three sides:
3 cm 5 cm 6 cm

⑥

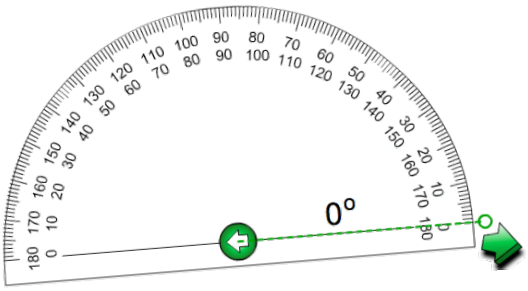

Draw one with these three angles:

50º, 30º, 100º

<u>Congruence Theorems:</u>

SSS

SAS

ASA

AAS

SSA

(Note: Page 727 table in book is really useful.)

Prove that opposite sides and angles of a parallelogram are congruent.